Nom : _____

Date : __/__/__

Exercices d'entraînement
Les fractions (1) -

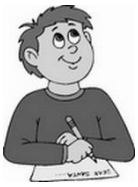

Op. _

Exercice 1 : Indique la fraction correspondant à la partie grisée

1

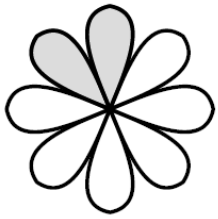	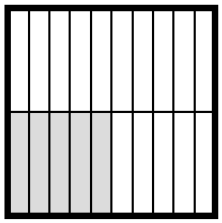	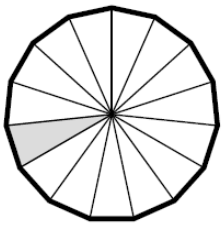	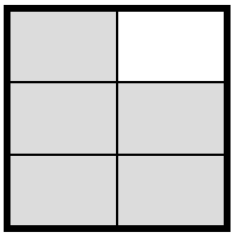
___	___	___	___

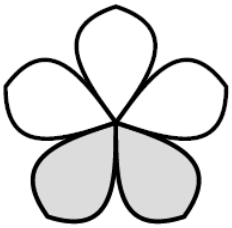	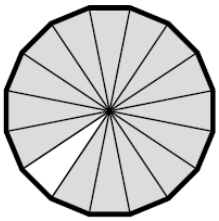	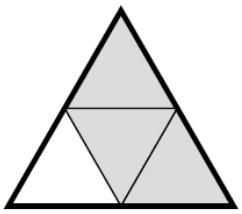	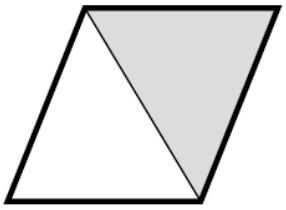
___	___	___	___

Exercice 2 : Colorie pour représenter graphiquement la fraction

1

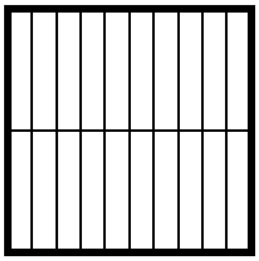	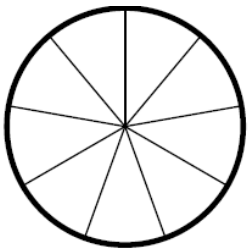	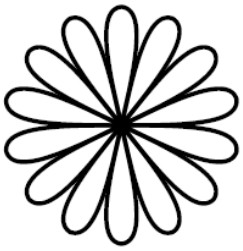	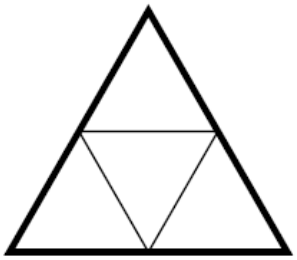
$\frac{11}{20}$	$\frac{8}{9}$	$\frac{7}{14}$	$\frac{3}{4}$