Prénom : ..... Date : .....

Séance 74 Les nombres de 40 à 69

1

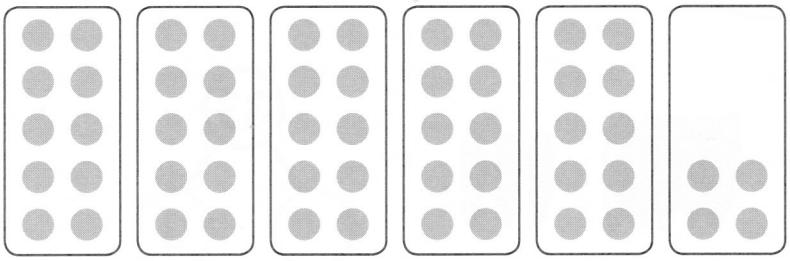

Observe l'exemple puis complète.

Exemple

54

cinquante-quatre

a)

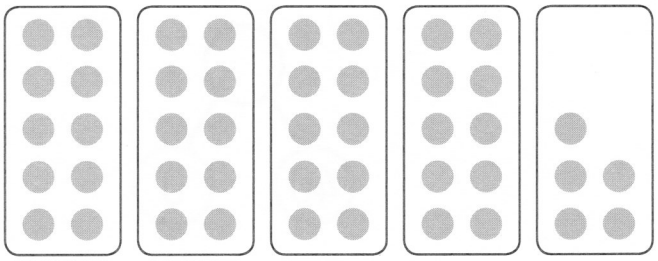

b)

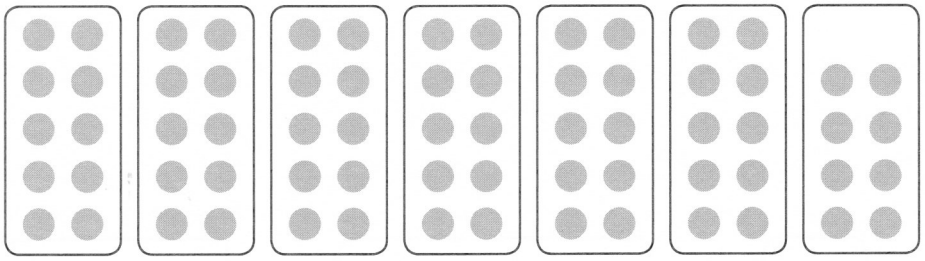

c)

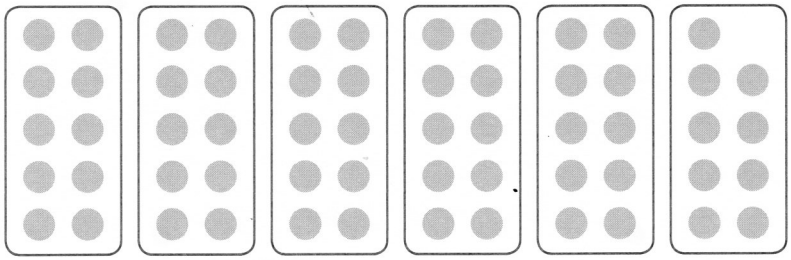

2 a) Quel nombre vaut 1 de plus que 59 ? ☐

b) Quel nombre vaut 1 de moins que 50 ? ☐

© La Librairie des Écoles 2019

Prénom : ..... Date : .....

3 Complète les familles de nombres.

a)

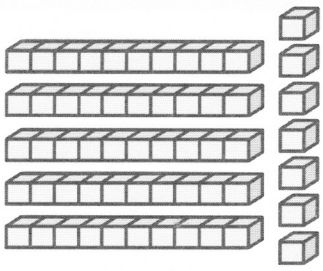

50 7

b)

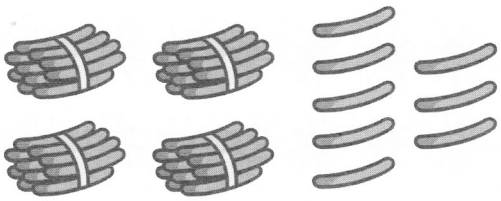

40

48

c)

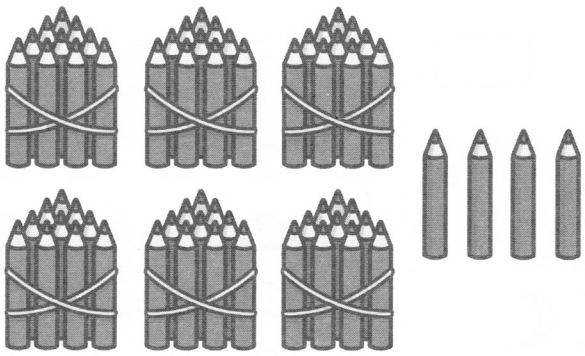

4

64

4 Relie.

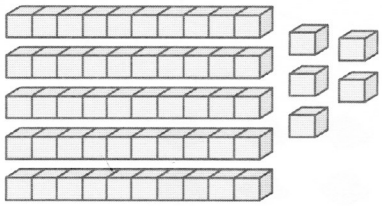

41

7 et 40

1 de plus que 59

soixante

47

1 de plus que 40

55

© La Librairie des Écoles 2019