Prénom : ..... Date : .....

Séance 75 Comptons en faisant des groupes de 10

1 Entoure des groupes de 10.
Compte puis complète.

a)

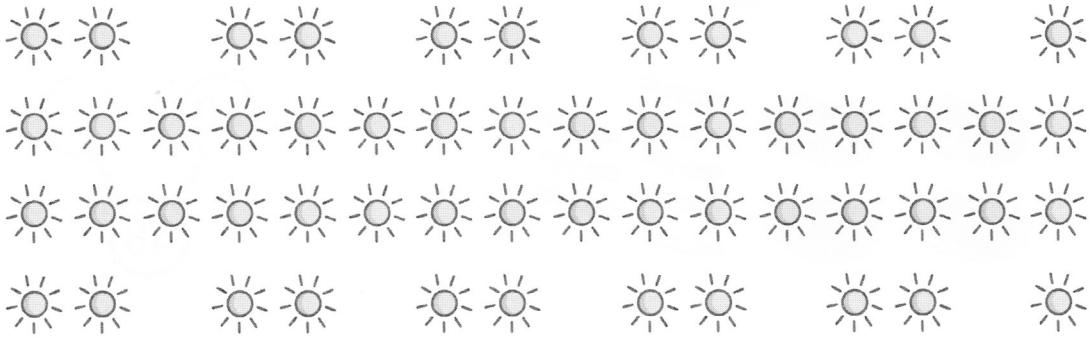

b)

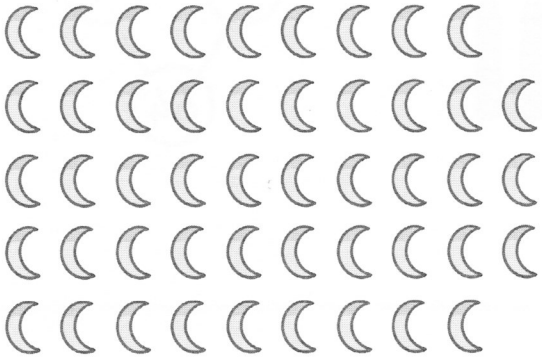

c)

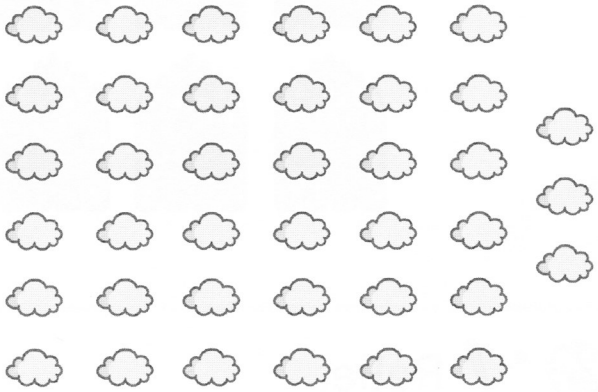

d)

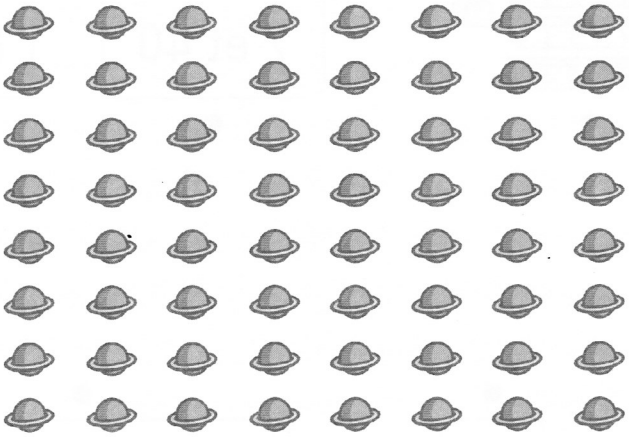

© La Librairie des Écoles 2019

Prénom : ..... Date : .....

2 Complète.

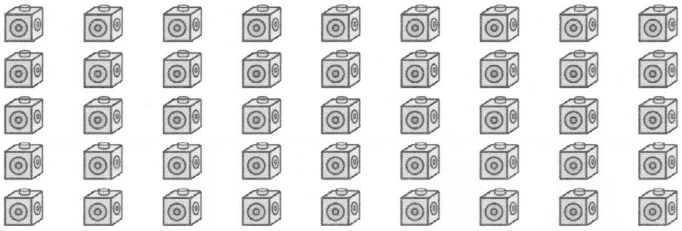

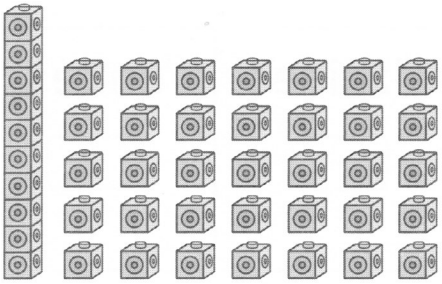

Voici 45 cubes isolés.

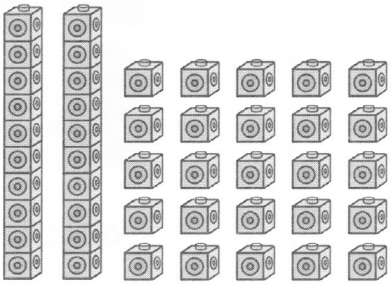

1 groupe de 10 cubes
et 35 cubes isolés

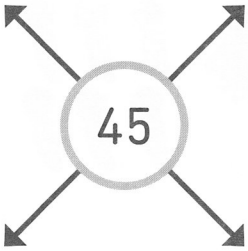

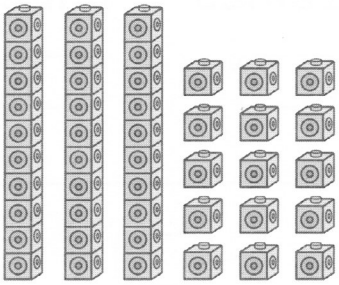

☐ groupes de 10 cubes
et 25 cubes isolés

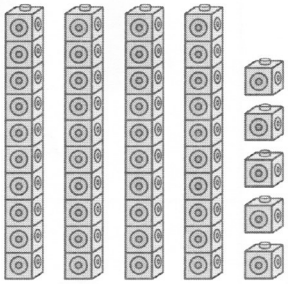

3 groupes de 10 cubes
et ☐ cubes isolés

☐ groupes de 10 cubes
et ☐ cubes isolés

3 Relie.

20 + 5

61

1 de plus que 60

49

3 groupes de 10

30

1 de moins que 50

25

© La Librairie des Écoles 2019